Taktik-Training – Matt in zwei Zügen

Löse die Aufgaben 10-18 und notiere die Lösungen!

4	D	Drohung
3	A	Angriff
2	S	Schlagen
1	S	Schach

Name: _____ JS Z1-L10

Datum: 18.11.2024

Sportvereinigung Rommelshausen e.V. ...gemeinsam in die Zukunft!

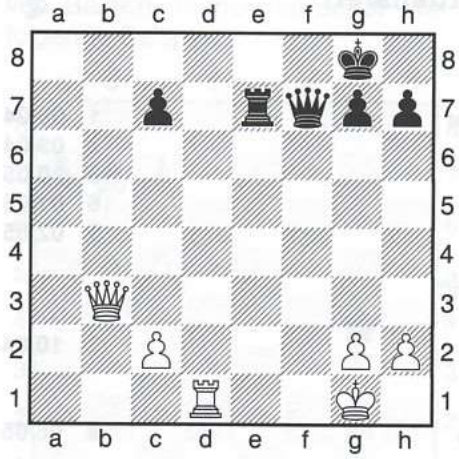

10.

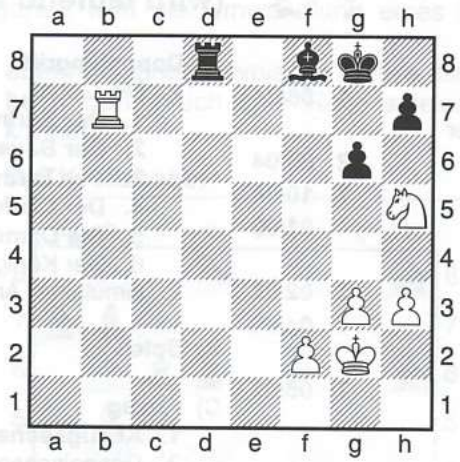

Weiß am Zug

13.

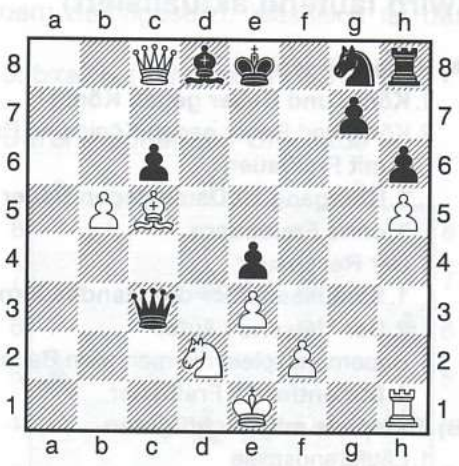

Weiß am Zug

16.

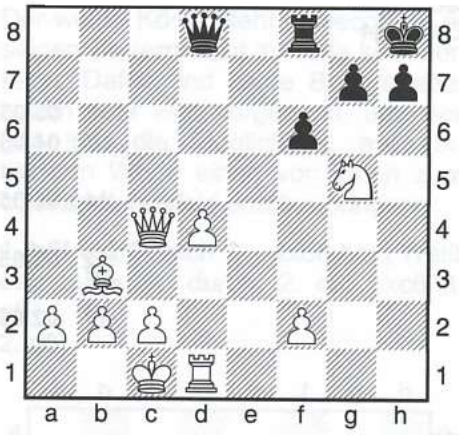

Weiß am Zug

11.

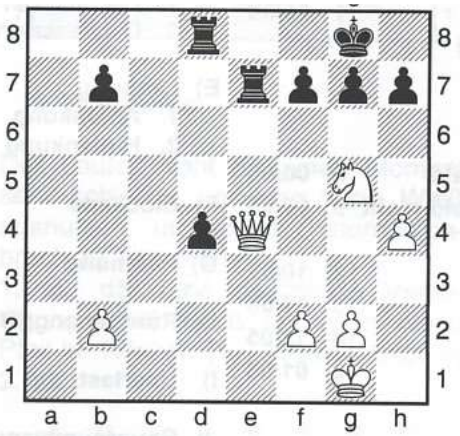

Weiß am Zug

14.

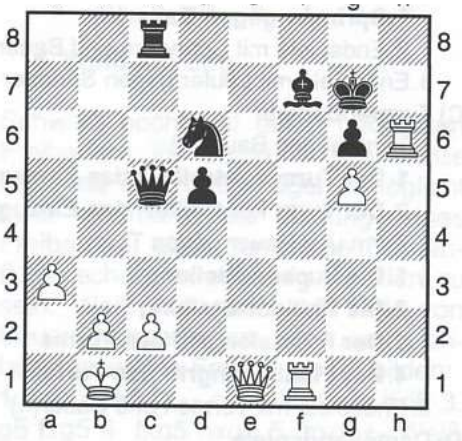

Weiß am Zug

17.

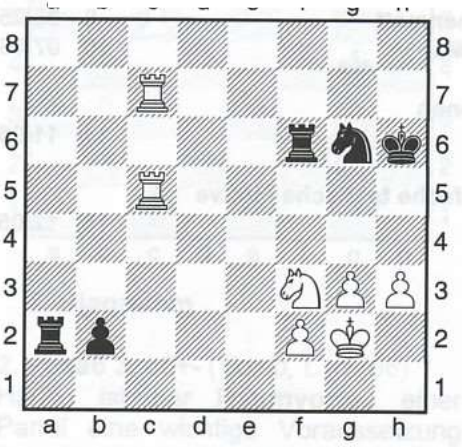

Weiß am Zug

12.

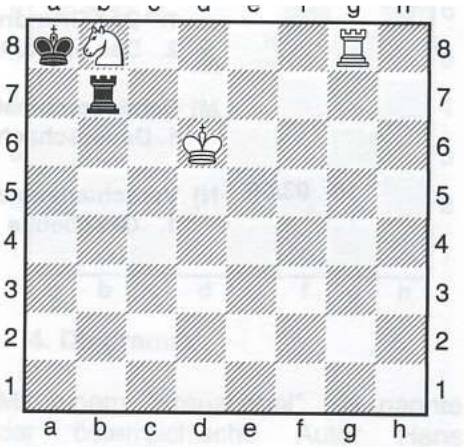

Weiß am Zug

15.

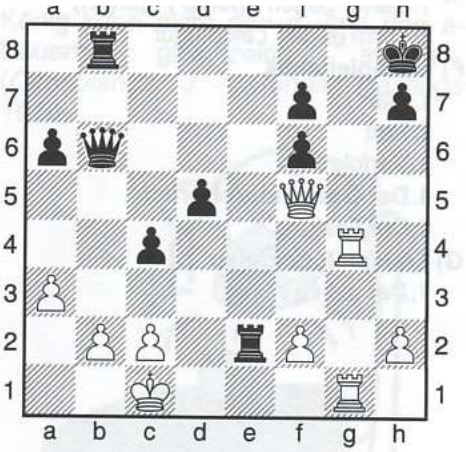

Weiß am Zug

18. Weiß am Zug